Name _____ Date _____

COUNT AND MATCH

Draw a line from each number to the correct amount of objects in each box.

1

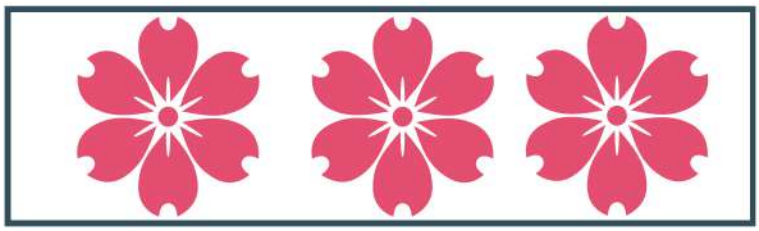

2

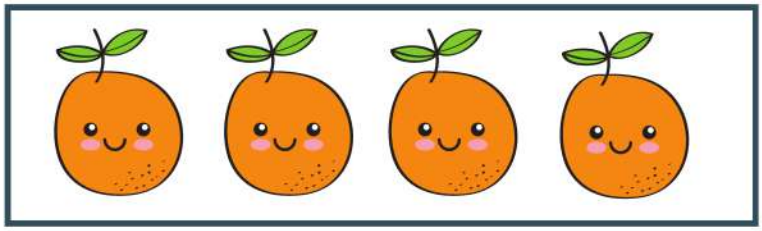

3

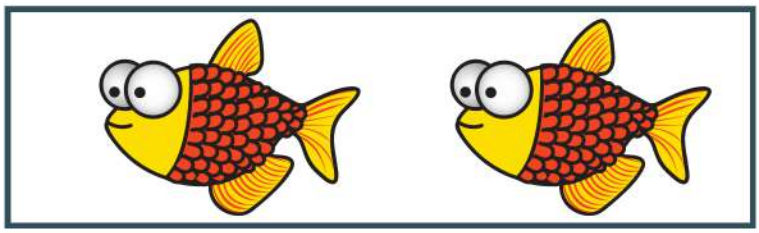

4

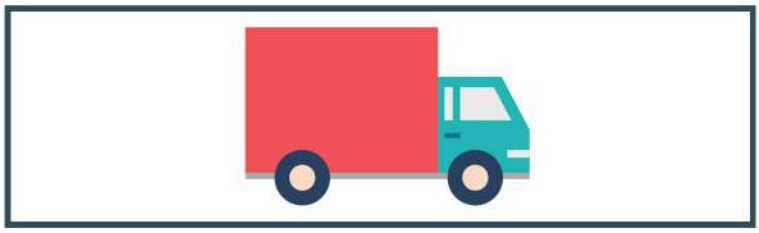

5

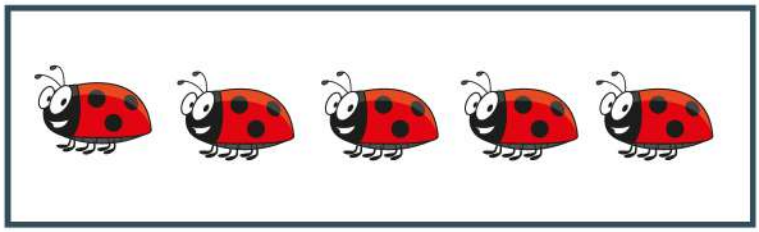