Name_____ Date _____

Fruit Subtraction!

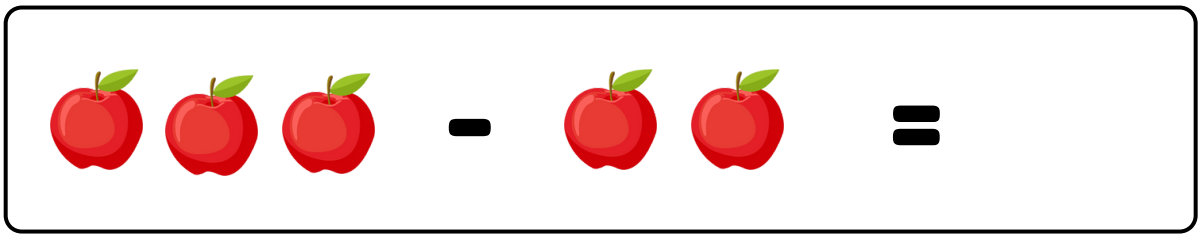

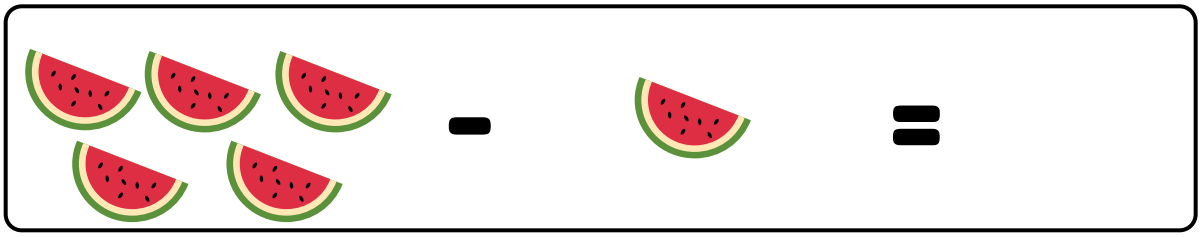

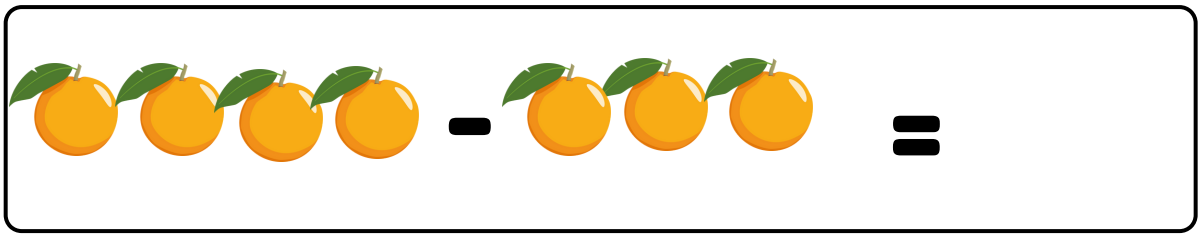

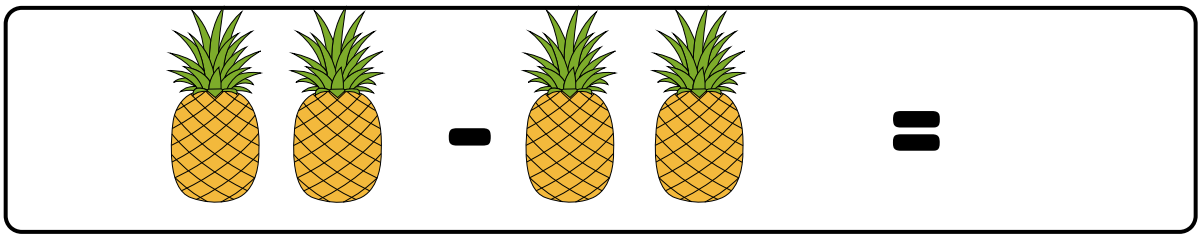

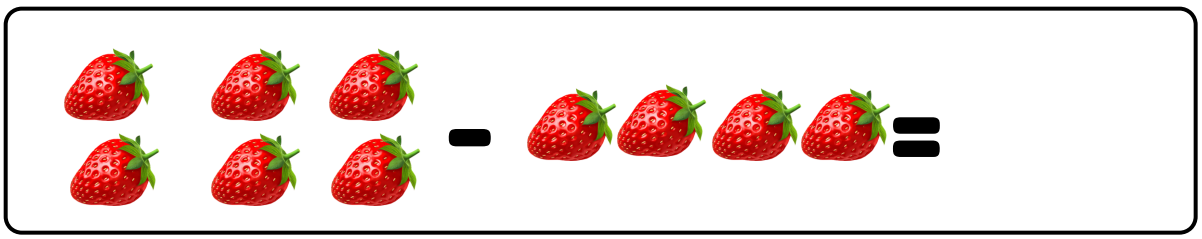

Find the difference in each equation. Write your answer after the equal sign.