Name_____ Date _____

Fish subtraction

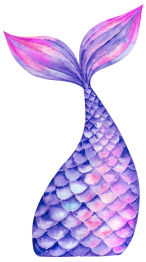

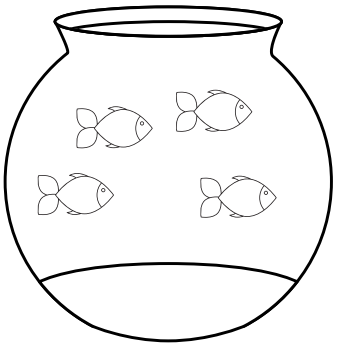

Cross off the fish to help solve the equations:

4 - 1 =

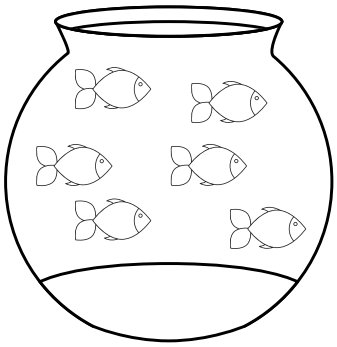

6 - 2 =

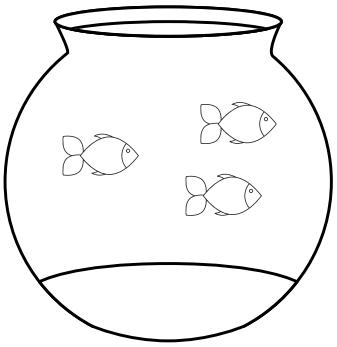

3 - 2 =

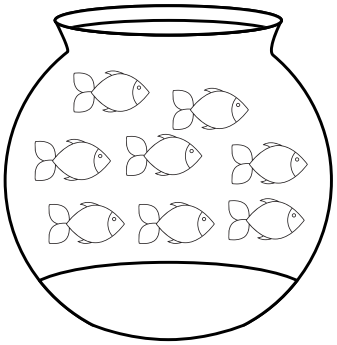

8 - 5 =

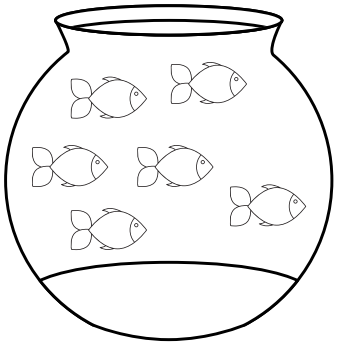

6 - 3 =

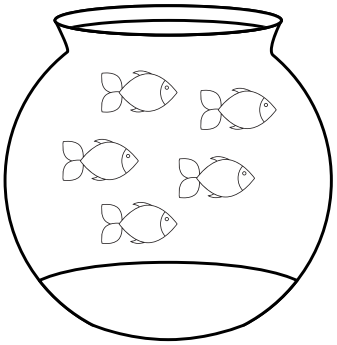

5 - 3 =

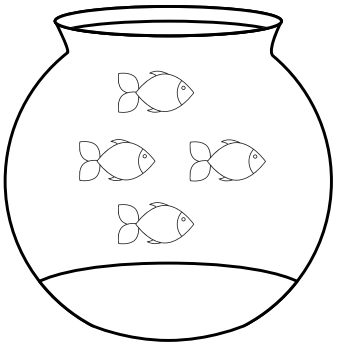

4 - 4 =

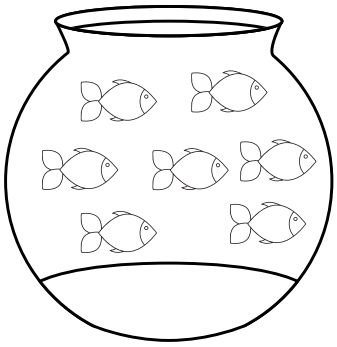

7 - 3 =

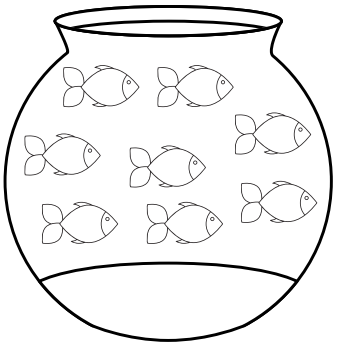

8 - 4 =