Name_____ Date _____

TIME: O'CLOCK

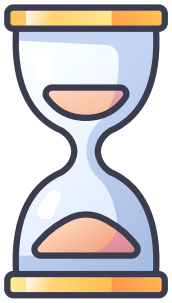

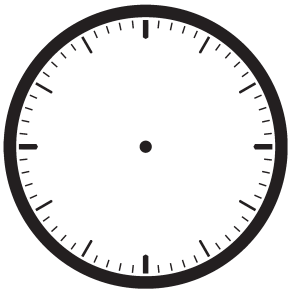

Write the time on the clocks below:

3:00

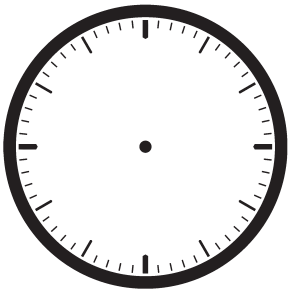

4:00

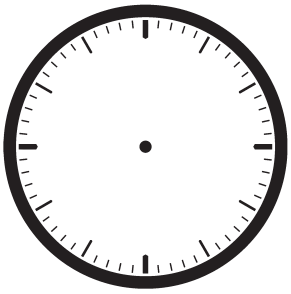

9:00

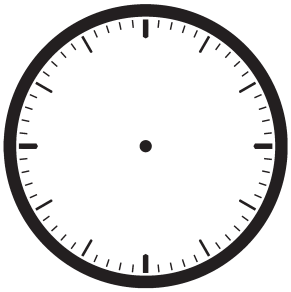

12:00

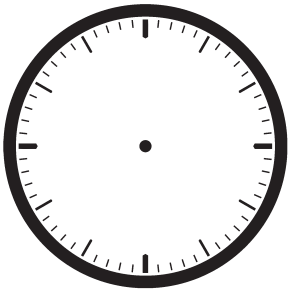

6:00

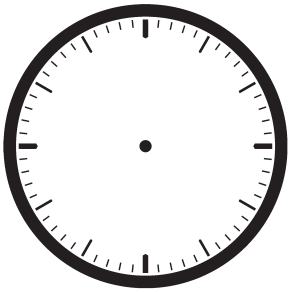

11:00

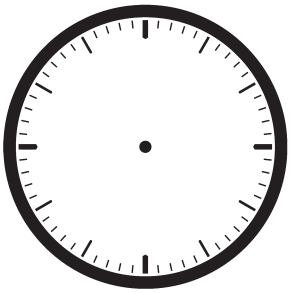

7:00

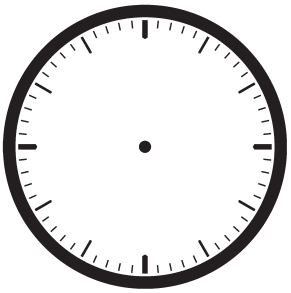

1:00

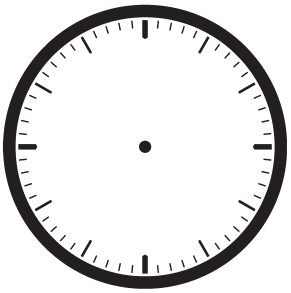

2:00