Name_____ Date _____

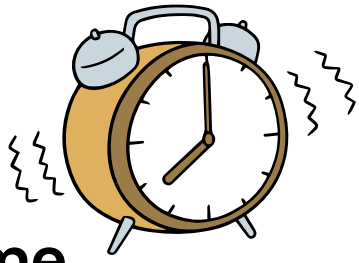

Telling Time

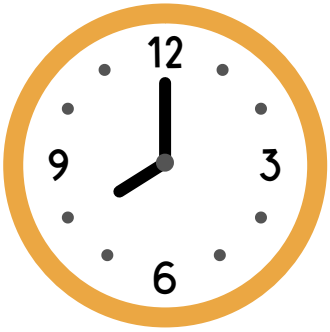

Read the clock and write the time in the section below.

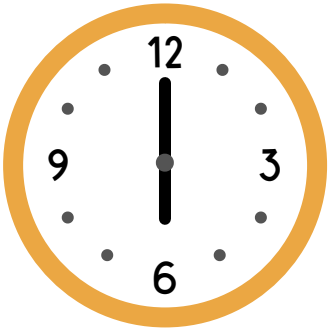

:

:

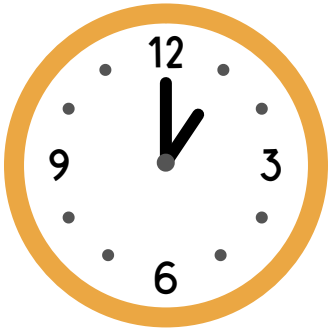

:

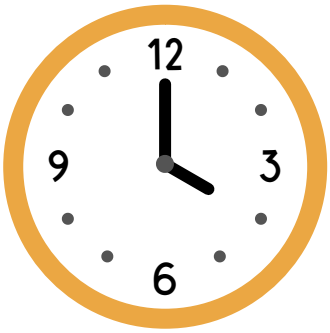

:

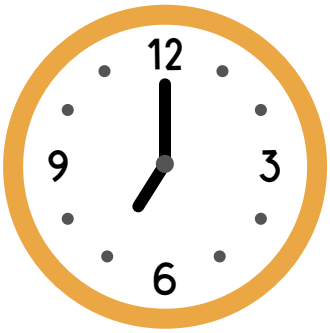

:

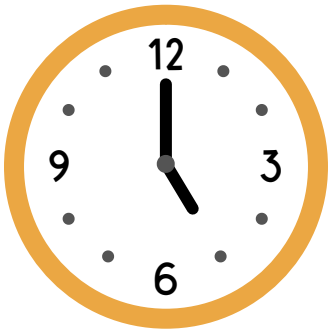

:

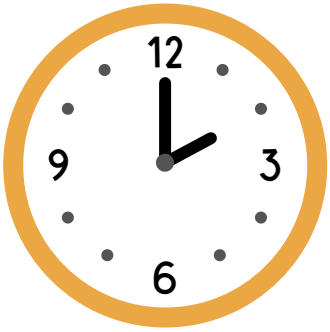

:

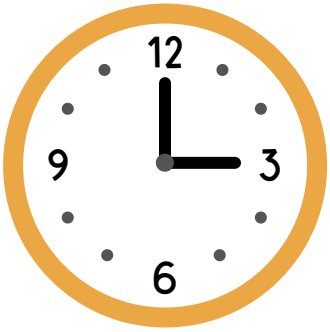

:

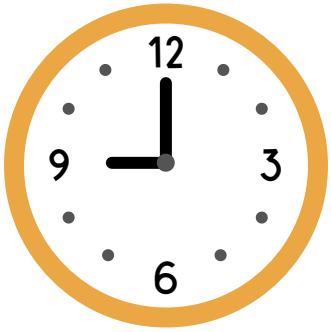

: