Name _____ Date _____

GRAPHING

Count and graph the items listed. Then answer the questions below.

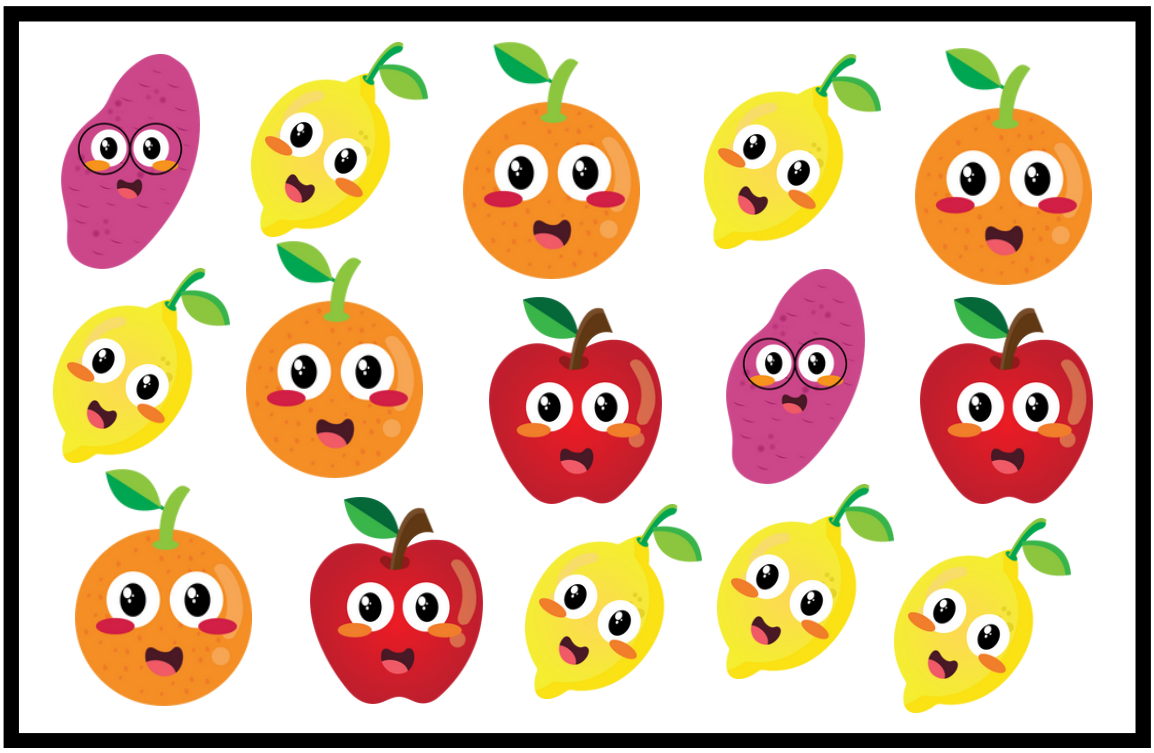

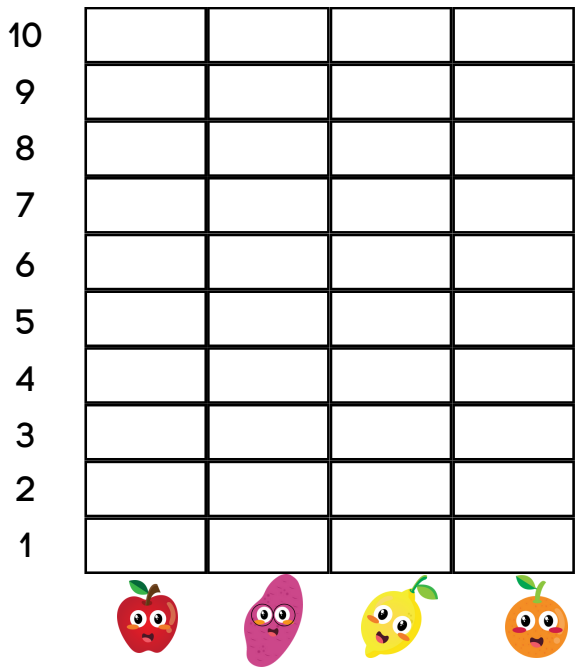

How many of each?

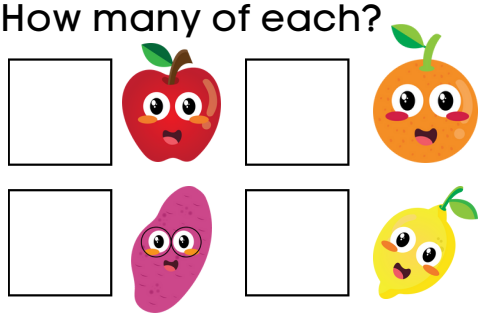

Which item did you find the most of?

_____

Which item did you find the least of?

_____