Name_____ Date _____

Subtraction

Calculate the subtraction of the school supplies below.
The first one is done for you.

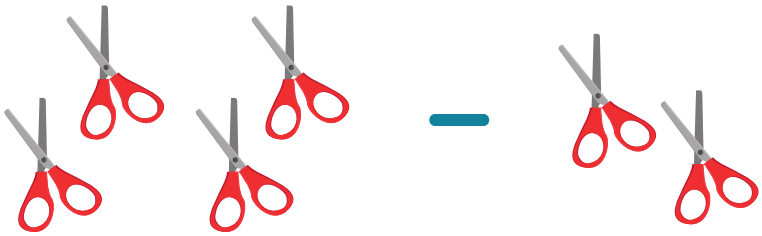

2

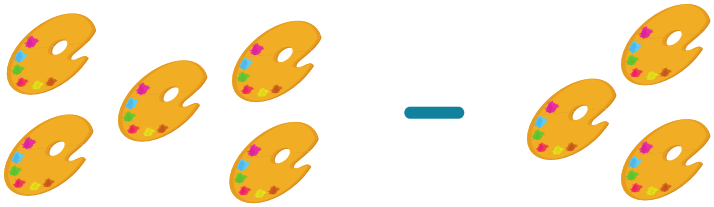

.....

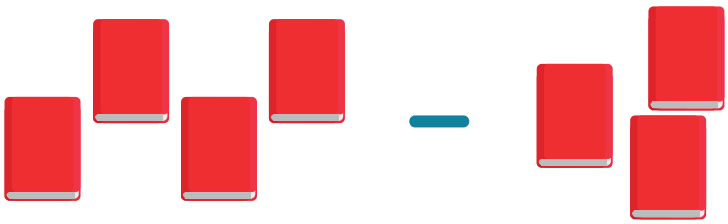

.....

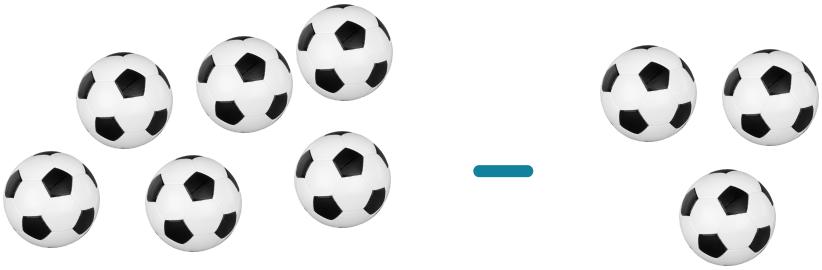

.....

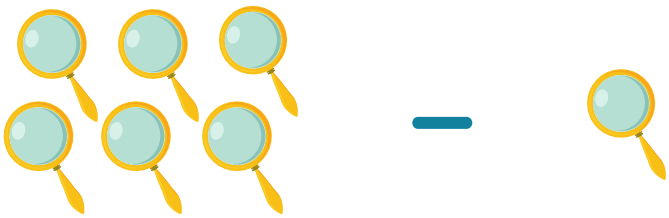

.....